If you can print the worksheet: Colour the coins that equal the amount in the left corner

If you **cannot** print the worksheet: Write the amount in the left corner into your book and draw the coins that total the amount.

12p

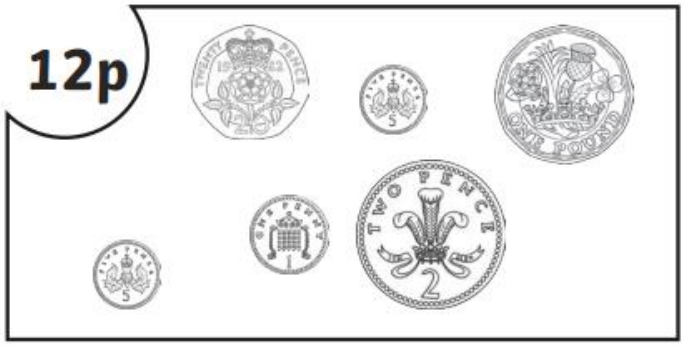

17p

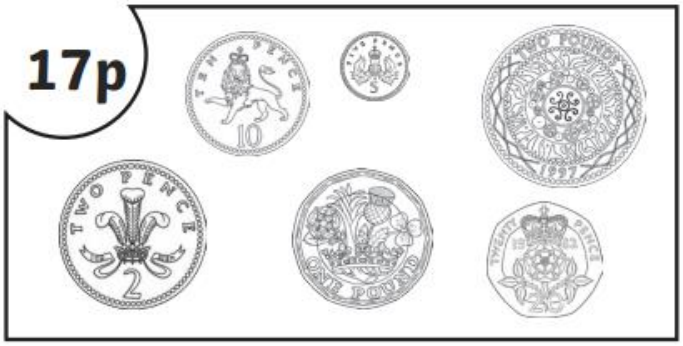

24p

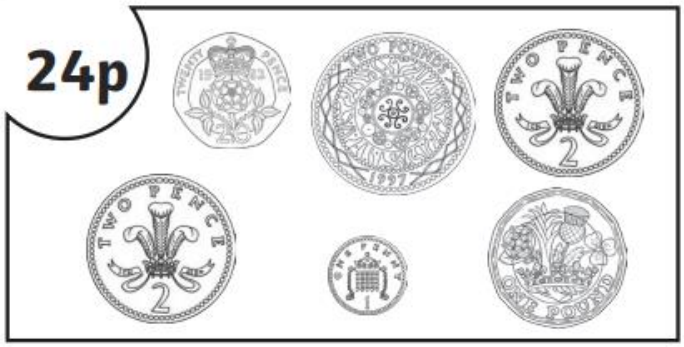

31p

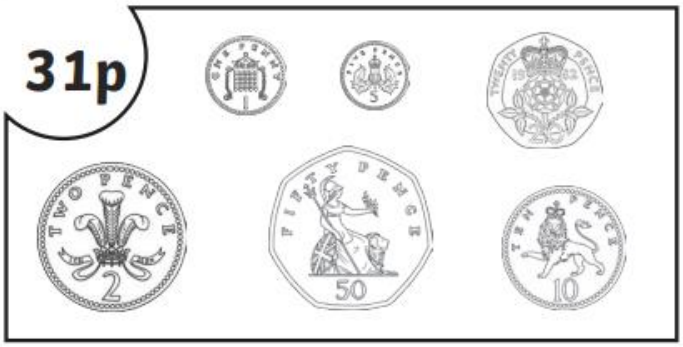

50p

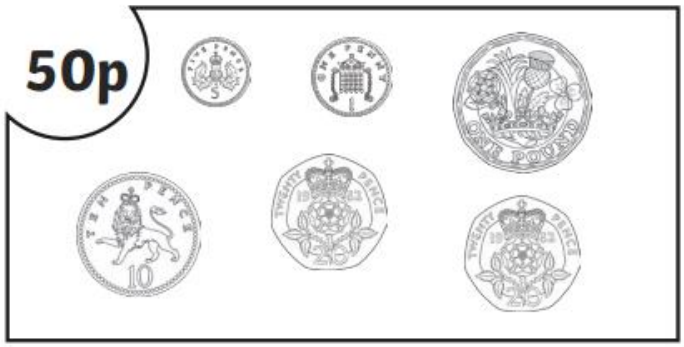

56p

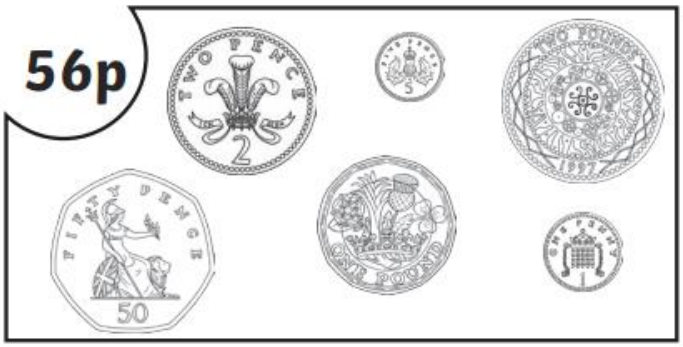

80p

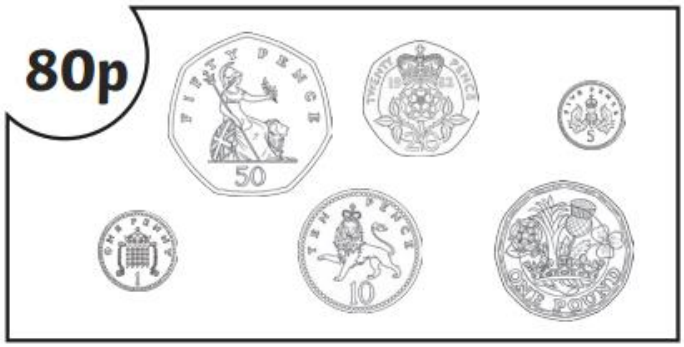

£1.70

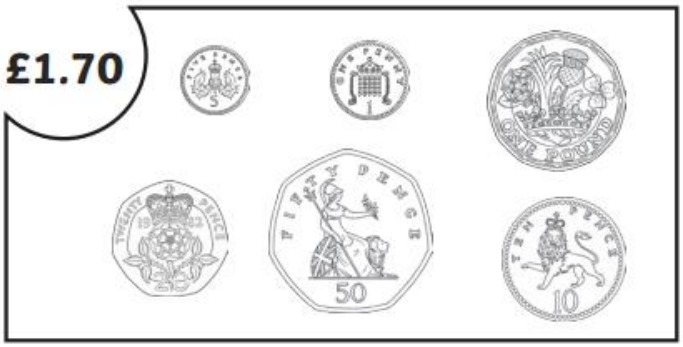

A packet of sweets costs £1 and 20p. Who has enough money to buy it?

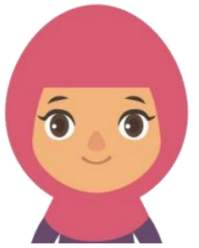

Aman

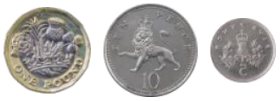

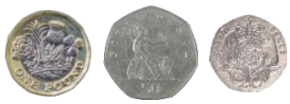

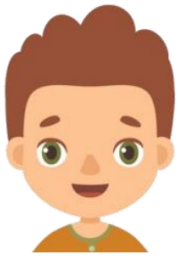

Harry

A football costs £13 and 55p. Who has enough money to buy it?

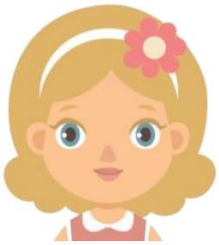

Sophie

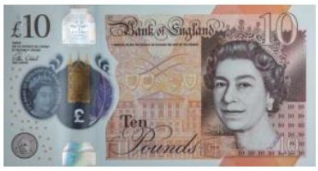

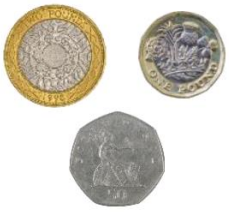

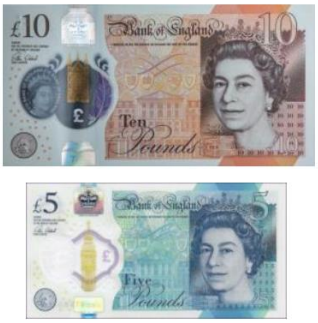

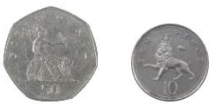

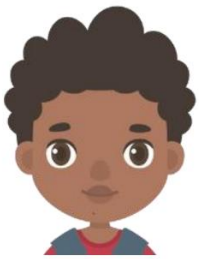

Victor

A sledge costs £15 and 20p. Who has enough money to buy it?

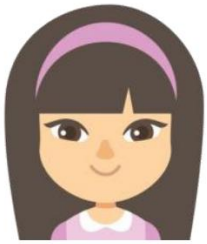

Jane

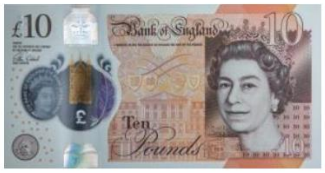

£2

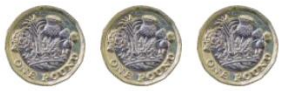

3 twenty-pence coins

1 five-pound note

3 two-pound coins

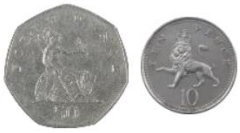

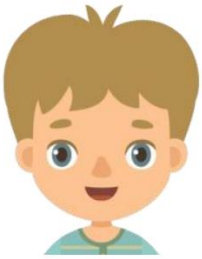

Brad